SIGNAL SPARKS PREDICTION TEST 1
Kenya Certificate of Primary Education

506

SIGNAL Publishers
Igniting thinking

— SOCIAL STUDIES AND RELIGIOUS EDUCATION —

June. 2022 - 2 hours 15 minutes

INSTRUCTIONS TO CANDIDATES (Please read these instructions carefully)

1. You have been given this question booklet and a separate answer sheet. The question booklet contains 50 questions.
2. Do any necessary rough work in this booklet.
3. When you have chosen your answer, mark it on the **ANSWER SHEET**, not in the question booklet.

HOW TO USE THE ANSWER SHEET

4. Use an ordinary pencil only.
5. Confirm the answer sheet that you have been provided with has the following:

   YOUR INDEX NUMBER
   YOUR NAME
   NAME OF YOUR SCHOOL

6. Do not make any marks outside the boxes.
7. Keep the sheet as clean as possible and do not fold it.
8. For each of the questions 1-50, four answers are given. The answers are are lettered A, B, C and D in each case only **ONE** of the four answers is correct. Choose the correct answer.
9. On the answer sheet the correct answer is to be shown by drawing a **dark line** inside the box in which the letter you have chosen is written.

Example
In the Question Booklet:

12. The following rivers drain into the Atlantic Ocean **except**
A. R. Kasai
B. R. Orange
C. R. Ruvuma
D. R. Cunene.

The correct answer is **C. (R. Ruvuma).**

On the answer sheet:

12. |A| |B| |C| |D| **30.** |A| |B| |C| |D| **48.** |A| |B| |C| |D| **66.** |A| |B| |C| |D| **84.** |A| |B| |C| |D|

In the set of boxes numbered **12**, the box with the letter C printed in it is marked.

10. Your **dark line MUST** be within the box.
11. For each question **ONLY ONE** box is to be marked in each set of four boxes.

This Question Paper consists of 12 printed pages.

©*Signal Publishers Limited 2022*

SIGNAL Publishers
Igniting thinking

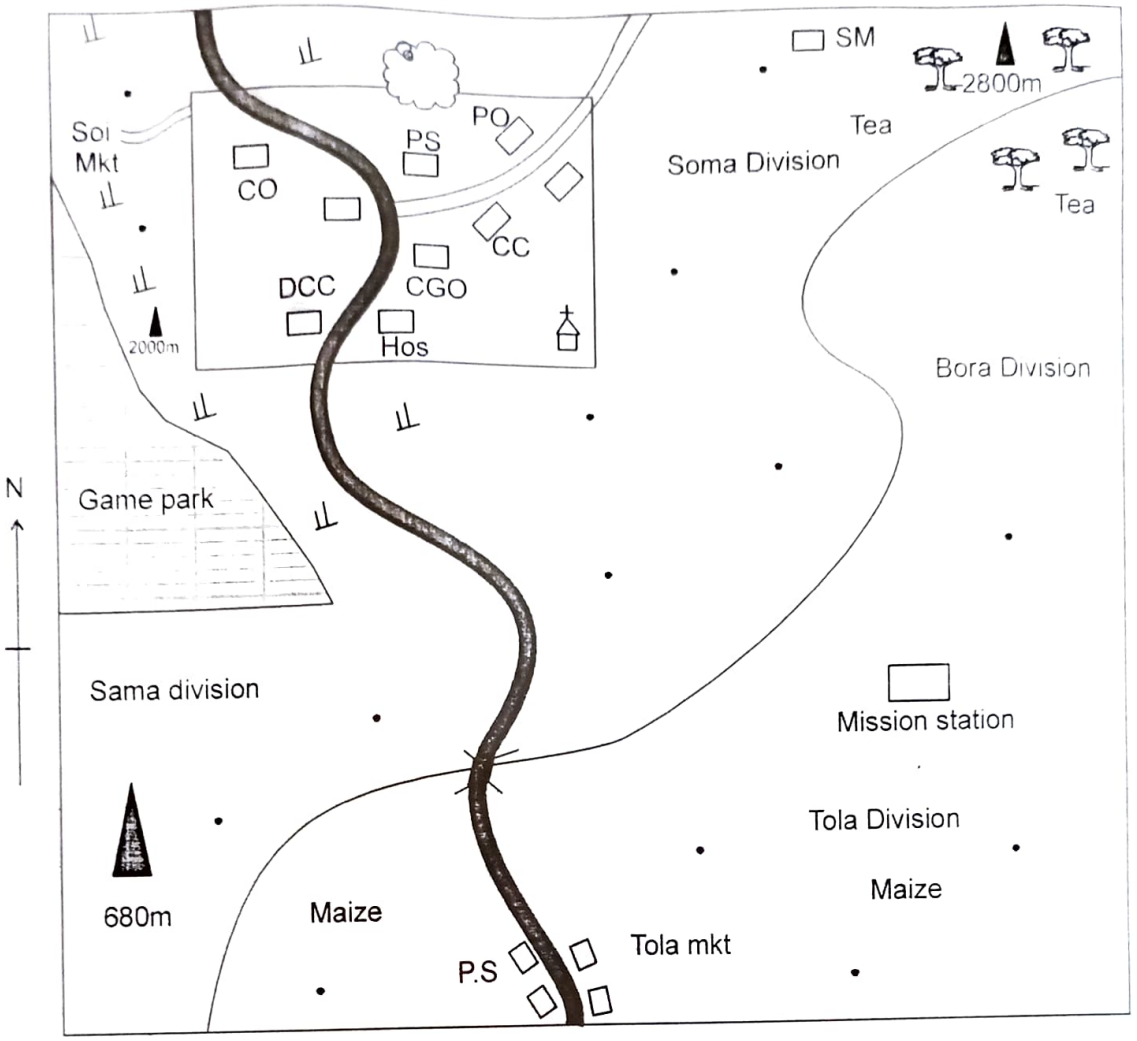

POA AREA

Scale: 0 1 2 3 4 5 6 7 8 9 10 11 12 13 14

KEY

	Forest	P.O	Post office	DCC	Deputy County Commisioner
	Murram road		Settlements	MKT	Market
	Tarmac road		Scrubs	C.C.	Chief's camp
HOS	Hospital	CGO	County Government office		River and bridge
	Quarry		Hill tops	P.S	Police station
CO	County Office	SM	Saw Mill		Church

Study the map of Poa Area and answer questions 1 - 7.

1. What is the direction of the quarry from mission station?
   A. North East
   B. South West
   C. South East
   D. North West.

2. What is the approximate area of the Game park in Poa area?
   A. 12.5km^2
   B. 6km^2
   C. 6.5km^2
   D. 36km^2

3. The following economic activities are carried out in Poa area **except**
   A. crop farming
   B. mining
   C. lumbering
   D. fishing.

4. The climate of the area around Soi market can be described as
   A. cool and wet
   B. hot and wet
   C. cool and dry
   D. hot and dry.

5. The **highest** point in Poa area is **likely** to be around
   A. Tea factory
   B. Soi market
   C. Gamepark
   D. Tola market.

6. Poa area is **most** likely to be administered by
   A. chief
   B. county commissioner
   C. deputy county commissioner
   D. chief.

7. The business people in Poa market are **likely** to obtain their trading licences from
   A. police station
   B county government offices
   C. deputy county commissioner's office
   D. chief's camp.

8. Which one of the following is **not** an export item of Somalia?
   A. Livestock products
   B. Bananas
   C. Hides
   D. Coffee.

9. Which one of the following groups consists of the members of the cabinet in Kenya?

A. President Attorney general Cabinet secretary	B. Deputy president Chief justice President
C. Attorney general Head of civil service Senators	D. President Chief justice Deputy president

10. The system of colonial administration applied by the Germans in Tanganyika was
    A. assimilation
    B. indirect rule
    C. association
    D. direct rule.

11. The following are language groups found in central Africa **except**
    A. Batwa
    B. Bakongo
    C. Balunda
    D. Botswana.

12. In Kenya maize is grown in large scale in
A. Uasin Gishu county
B. Nakuru county
C. Trans - Nzoia county
D. Bungoma county.

13. The **main** reason why most farmers do not practise battery cage system of poultry keeping in Kenya is because it
A. is labour intensive
B. is prone to diseases
C. requires a lot of capital
D. can only be practised in urban areas.

14. The **main** tourist attraction in Switzerland is
A. snow capped mountains
B. beautiful glacial sceneries
C. warm sandy beaches
D. major historical sites.

15. Which one of the following political parties led Ghana to independence in 1957?
A. Ghana African National Union.
B. National Democratic Party.
C. United Gold Coast Convention.
D. Convention People's Party.

16. Which one of the following types of fish is **likely** to be caught in Lake Victoria?
A. Lobster
B. Tuna
C. Trout
D. Mullet.

17. When Kenya became a republic, the title of the head of government was
A. president
B. governor
C. prime minister
D. queen.

18. The following ocean currents are warm **except**
A. Canary currents
B. Somali currents
C. Aghulas currents
D. Equatorial Guinea currents.

19. In Kenya, the court system is made up of
A. magistrates court and the subordinate courts
B. court of appeal and Kadhi courts
C. superior and subordinate courts
D. supreme and high court.

20. Below are statements about a regional organization.
(i) It was formed in 1994.
(ii) It has headquarters in Djibouti.
(iii) It helps conserve the environment.
The organization described above is
A. East African Community
B. Inter Governmental Authority Development
C. Common Market for East and Southern Africa
D. African Union.

21. Which one of the following groups of towns in Kenya are cities?

A.	B.	C.	D.
Mombasa	Eldoret	Nairobi	Mombasa
Nairobi	Kisumu	Nyeri	Kisumu
Nakuru	Nakuru	Eldoret	Kitale

22. The country that borders Kenya to the West is
A. Somalia
B. Uganda
C. Tanzania
D. Ethiopia.

23. Which one of the following is a social right of citizens in Kenya? Right to

A. vote

B. work

C. own property

D. privacy.

24. Which one of the following methods of irrigation is used in Perkerra irrigation scheme?

A. Canal irrigation.

B. Basin irrigation.

C. Furrow irrigation.

D. Trickle irrigation.

25. The road safety education is important in Kenya because it

A. enables the country to know the number of deaths on road

B. helps to train motorists

C. helps to reduce number of road accidents

D. helps reduce road carriage in the country.

26. Which one of the following is a traditional method of communication? Use of

A. social media

B. internet

C. letters

D. messengers.

27. Which one of the following pre-historical sites is **correctly** matched with the country where it is found?

Archeological site	**Country**
A. Lolwi	Kenya.
B. Olduvai gorge	Uganda.
C. Hargesia	Ethiopia.
D. Olorgesailie	Tanzania.

28. In which month is the sun overhead the tropic of Carpricorn?

A. March

B. December

C. September

D. June

29. What is dual citizenship?

A. A foreigner applying to become a citizen of Kenya.

B. Having citizenship of only one country.

C. Becoming a citizen of another country.

D. Having citizenship of two countries.

30.

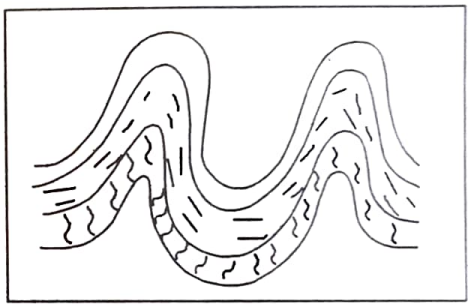

The diagram below represents a type of a mountain. Use it to answer question 35.

The type of mountains represented in the above diagram was formed as a result of

A. erosion

B. faulting

C. folding

D. volcanicity.

31. The type of vegetation found in Eastern Madagascar and Gabon is

A. mountain vegetation

B. tropical rainforest

C. semi-desert vegetation

D. swampy vegetation.

32. Which one of the following statements is **true** about the political organization of the San?
A. They were ruled by chiefs.
B. Disputes were settled in courts.
C. They had a council of ministers.
D. Decision making was through mutual agreement.

33. Which one of the following factors will help to reduce conflict in the society?
A. Poverty
B. Favourism
C. Equal distribution of resources
D. Tribalism.

34. The following are areas with high population density **except** the
A. dense Congo forests
B. shores of lake Victoria
C. Natal province of South Africa
D. Nile Delta.

35. Which one of the following factors has led to rapid population growth in Kenya?
A. Improved infrastructure.
B. Higher education.
C. Improved family planning.
D. Improved medical care.

36. The following are uses of petroleum **except**
A. road construction
B. making rubber
C. making hospital plasters
D. used as a lubricant.

37. In the Kenyan national flag the red colour represents
A. common struggle
B. vegetation
C. land
D. people.

38. Pyrethrum is important to the economy of Kenya **mainly** because it
A. is the leading foreign exchange earner
B. has led to development of infrastructure
C. has led to growth of industries
D. has created employment.

39. The **main** problem facing wildlife in Eastern Africa is
A. poaching
B. poor infrastructure
C. terrorism
D. high taxes.

40. Which one of the following countries is **correctly** matched with its capital city?

Country	Capital city
A. Sudan	Juba
B. Libya	Tunis
C. Equatorial Guinea	Malabo
D. Cote de voire	Ouogadougou

41. Which one of the following countries is served by the Trans-Saharan Highway?
A. Chad
B. Mali
C. Benin
D. Niger

42. The **main** source of revenue to the National Government of Kenya is
A. grants from National Government
B. taxes
C. sale of business licences
D. court fees.

43. A business man wants to establish a bakery in a local market. The **main** factor that would determine the location of the bakery is

A. availability of cheap labour

B. government policy

C. availability of raw materials

D. demand for bread.

44. Which one of the following marriage systems is presided over by the deputy county commissioner?

A. Civil marriage.

B. Religious marriage.

C. Customary marriage.

D. Muslim marriage.

45. The **main** reason that led to the fall of the Old Ghana kingdom was

A. attack by Almoravids

B. the rise of Mali kingdom

C. the recapture of Awadghost town

D. political disputes at the king's palace.

46. Lake Bangweulu was formed as a result of

A. volcanicity

B. human activity

C. downwarping

D. faulting.

47. The **main** cause of conflict in the society in Kenya is

A. scarcity of resources

B. poor leadership

C. laxity

D. poverty.

48. Three of the following are benefits of democracy **except** that it

A. enables formation of many political parties

B. allows equal distribution of resources

C. allows freedom of expression

D. enables people to have equal land in the country.

49. Three of the following are elements of a good citizen in Kenya **except**

A. participating in general elections

B. being patriotic to the country

C. owning property in the country

D. obeying the laws of the country.

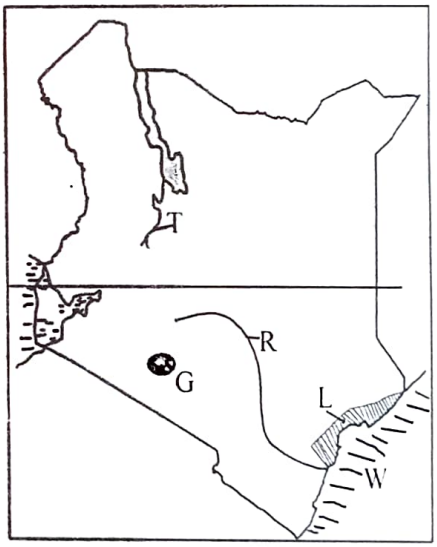

Use the map below to answer the questions 50 - 53.

50. The **main** economic activity in the area marked **G** is

A. crop farming

B. mining

C. pastoralism

D. lumbering.

51. The rivers marked **T** and **R respectively** are

A. R. Athi and R. Ewaso Nyiro

B. R. Nzoia and R. Tana

C. R. Turkwel and R. Suguta

D. R. Kerio and R. Athi.

52. The **main** tourist attraction in the region marked **W** is

A. beautiful sceneries

B. warm sandy beaches

C. historical sites

D. wildlife.

53. The town marked **L** on the map is

A. Mombasa

B. Lamu

C. Malindi

D. Voi.

54. The **most** serious problem facing natural forests in Kenya is

A. destruction of trees by wild animals

B. loss of top soil through erosion

C. limited market for timber

D. overexploitation by humans.

55. At what stage of human evolution did human beings assume the grasping thumb?

A. Home erectus.

B. Homo sapiens.

C. Homo habilis.

D. Homo sapiens sapiens

56. Which one of the following is **true** about both Mzee Jomo Kenyatta and Kwame Nkrumah? They both

A. were founder members of OAU

B. led their countries to independence

C. fought against white dominion

D. introduced free primary education.

57. Which one of the following courts in Kenya has the power to hear civic and parliamentary election petitions?

A. Supreme court.

B. Court of appeal.

C. Court martial.

D. High court.

58. Class eight teacher intends to take pupils to visit Volta river project. Which one of the following dams are they **likely** to see?

A. Aswan High Dam

B. Akosombo dam

C. Kariba dam

D. Masinga dam.

59. Who among the following school administrators instils discipline among the pupils in school?

A. School chairperson.

B. Headteacher.

C. Deputy headteacher.

D. Head of department.

60. Who among the following is a member of the county executive committee?

A. Deputy governor.

B. Ward representative.

C. Clerk.

D. Team treasurer.

PART II: RELIGIOUS EDUCATION
SECTION B
CHRISTIAN RELIGIOUS EDUCATION

61. Which one of the following was a result of disobedience of human beings in the garden of Eden? They were to
A. become old
B. fill the earth
C. face death
D. cultivate the land.

62. During Noah's time, God punished people for their wickedness by sending
A. locusts
B. earthquake
C. floods
D. gnats.

63. The **main** lesson Christians learn from the incident when Joseph was put in prison in Egypt is that they should
A. act fairly to others
B. travel to new places
C. trust to God
D. overcome temptations.

64. The reason why Israelites smeared blood on the doorposts on the night of Passover in Egypt was to
A. show they were in hurry and haste
B. mark their houses
C. sacrifice to God
D. remind them of the suffering and slavery in Egypt.

65. Which one of the following commandments recongnizes the importance of leisure?
A. "Honour your father and mother."
B. "You shall not steal."
C. "Remember the sabbath day to keep it holy."
D. "You shall not worship other gods but Me."

66. The **main** achievement of king David was that he
A. ruled Israel with wisdom
B. killed Goliath
C. brought the Ark of covenant to Jerusalem
D. made Israel a wealthy nation.

67. ***"I inherited the vineyard from my ancestors," Naboth replied."The Lord forbid that I should let you have it"*(1st kings 21:3)** . From this incident of king Ahab and Naboth, Christians learn that they should
A. look after their gardens
B. enjoy fruits of their labour
C. work as a team
D. be fair in their dealings.

68. Who among the following prophets foretold that there would be a three year drought in Israel?
A. Prophet Elijah
B. Prophet Elisha
C. Prophet Jeremiah
D. Prophet Isaiah.

69. Prophet Elisha told the Shunamite woman that she was going to have a child because she was
A. a famous woman
B. a kind person
C. a hardworking person
D. in need of a miracle.

70. The **main** reason why King Herod wanted to kill the baby Jesus was that he feared Jesus
A. would overthrow his government
B. was born in a poor family
C. came from the house of David
D. was born in Bethlehem.

71. The **main** reason why Jesus was taken to the temple at the age of eight days was for
A. circumcision
B. dedication
C. celebrating the Passover
D. manifestation.

72. ***"Didn't you know that I have to be in my father's house."*(Luke 2:49)** When did Jesus say these words?
A. When he chased the traders from the temple.
B. During His baptism.
C. When He was found in the temple by His parents.
D. During His trial before Pilate.

73. Which one of the following parables of Jesus teaches about the value of the Kingdom of God? The parable of
A. midnight friend
B. mustard seed
C. sower
D. pearls.

74. According to the of teachings of Jesus, the greatest in the kingdom of God are those who
A. keep word of God in their hearts
B. are poor in spirit
C. preach the word of God
D. are humble and innocent.

75. A miracle of Jesus which shows that He is the universal saviour is the
A. healing Jairus daughter
B. healing woman with the flow of blood.
C. healing of Roman officer's servant
D. feeding of the five thousand people.

76. Who among the following people offered a tomb for the burial of Jesus Christ?
A. Nicodemus.
B. Simon of Cyrene.
C. Centurion soldier.
D. Joseph of Arimathea.

77. The Christian event celebrated to mark Christ's victory over death is
A. Easter
B. Ascension
C. Passover
D. Pentecost.

78. Which one of the following events took place during the Pentecost day?
A. There was an earthquake.
B. There was darkness.
C. Jesus ascended into heaven.
D. The believers spoke in different tongues.

79. Who among the following people was elected to replace Judas Iscariot?
A. Philip
B. Stephen
C. Mathias
D. Timothy.

80. Christians in the early church showed their unity by
A. reciting scriptures
B. singing hymns
C. sharing food
D. baptizing one another.

81. Who among the following African specialists is found in both Christianity and African traditional communities?
A. Diviners
B. Sorcerers
C. Magicians
D. Prophets.

82. In traditional African communities, sacrifices were made in order to
A. reduce one's livestock
B. prove one's abilities
C. show ones bravery
D. appreciate God's gift of life.

83. Which one of the following rituals is practised in both Christian and traditional death ceremonies?
A. Pouring libations.
B. Giving decent burial.
C. Reading eulogy.
D. Presentation of gifts to the deceased.

84. In both Christianity and traditional communities, children are told stories **mainly** to
A. teach them about their culture
B. entertain them
C. teach moral values
D. keep them busy.

85. The **best** leisure activity among the youths in Christianity is
A. listening to music
B. helping the needy
C. visiting relatives
D. playing games.

86. You have noticed that your friend has been sneaking out of school during class time and you would like him to stop. As a Christian, you should
A. report him to class prefect
B. threaten to end the friendship
C. avoid accompaning him
D. tell him the importance of obeying school rules.

87. Standard eight pupils went to the nearby market centre to clean it. A value demonstrated by the pupils is
A. tolerance
B. responsibility
C. loyalty
D. respect.

88. Tom, a standard eight pupil on his way to school saw his neighbour slip and fall down. Tom should
A. tell his neighbour to go to hospital
B. go back and tell his mother
C. hurry and go to school
D. assist his neighbour to get up.

89. You neighbour tells you that she no longer goes to church because she does **not** have a decent dress to put on the worship day. As a Christian, what is the **best** action for you to take?
A. Stop going to church.
B. Look for another church.
C. Advice her to continue going to church.
D. Ask a friend to assist her with a dress.

90. The **main** reason why Christians are against drug abuse in Kenya is that it leads to
A. addiction
B. poverty
C. disunity in the family
D. crime in the community.

PART II: RELIGIOUS EDUCATION
SECTION B
ISLAMIC RELIGIOUS EDUCATION

61. In Surah Al-Fatiha Muslims seek for Allah's guidance towards the
A. secular knowledge
B. right deeds
C. straight path
D. vices.

62. When Muslims receive any bad news they should say
A. Subhanallah wabihamdi.
B. Innalillahi wainnaa illaihi rajium.
C. Alhamdull rabil'alamin.
D. Lahaula Wala Quwwata Illa Billah.

63. Which one of the following attributes of Allah is **correctly** matched with its meaning?
A. Al-Musauwwir ~ The Creator.
B. Al-Qahhaar ~ The Provider.
C. Al-Fattaah ~ The Designer.
D. Al-Wahhab ~ The Giver.

64. One of the favours bestowed on the Muslims according to Surah Al-Qadr is
A. victory over enemies
B. relief from hardships
C. peace and goodness from Allah
D. protection from hell fire.

65. Which among the following statements is **true** about the Day of Judgement? It is the day when
A. Nabi Issa will come back
B. angels will come to earth
C. human beings will enter paradise
D. people will account for their deeds.

66. Which among the following was the first battle in the history of Islam and was fought during the holy month of Ramadhan?
A. Badr
B. Uhud
C. Khandaq
D. Hunain.

67. During Hijjatul Widaa, the Prophet **(S.A.W)** gave his sermon at mount
A. swafaa
B. Hira
C. Arafaat
D. Thaur.

68. Who among the following prophets was ordered to construct an ark by Allah?
A. Nuh **(A.S)**.
B. Adam **(A.S)**.
C. Musa **(A.S)**.
D. Ibrahim **(A.S)**.

69. Which one of the following Surah should a Muslim refer to on the treatment of beggars?
A. Ad-Dhuha
B. Al-Tiin
C. Al-Asr
D. Al-Qadr

70. The **correct** order of the events of the Day of Judgment is
A. assembling, resurrection, judgement, paradise/hell
B. resurrection, assembling, judgement, paradise/hell
C. resurrection, judgement, assembling, paradise/hell
D. assembling, judgement, resurrection, paradise/hell.

71. The first mosque to be built by the Prophet **(S.A.W)** was
A. Masjid Qubaa
B. Masjid Nabawi
C. Masjid Haram
D. Masjid Aqsa.

72. The difference between Idd and Jum'a prayer is that
A. Idd prayer has two rakaar while Jum'a has four rakaah
B. Idd prayer is obligatory while Jum'a is optional
C. Idd prayer is performed by men only while Jum'a is performed by both men and women
D. Idd prayer is performed in the morning while Jum'a is performed in the afternoon.

73. One of the following boxes contains the revealed books in their order of revelation. Which one is it?

A. Zabur, Injil, Taurat, Quran
B. Zabur, Taurat, Injil, Quran
C. Taurat, Injil, Zabur, Quran
D. Taurat, Zabur, Injil, Quran

74. In which one of the following acts did the Muslims demonstrate the spirit of "**harambee**"?
A. Writing of the treaty of Hudaibiya.
B. Writing of the constitution of Madina.
C. Construction of the Prophet's mosque.
D. Migration to Abbysinia.

75. A pillar of Islam that teaches Muslims that they will be held responsible for their deeds is belief in
A. Qadar
B. Allah
C. Qiyama
D. Angels.

76. According to the Hadith of the prophet **(p.b.u.h)** a sign of a hypocrite is
A. betraying of trust
B. having doubts in Allah **(s.w.t)**
C. performing acts for show off
D. neglecting swalat.

77. Which one of the following is the meaning of the term **Tawakul**?
A. Reliance on Allah.
B. Belief in Allah.
C. Fear of Allah.
D. Obedience to Allah.

78. Which one of the following is a ritual of Umrah?
A. Stoning Jamarat.
B. Visiting Arafat.
C. Performing twawaf
D. Offering a sacrifice.

79. It is forbidden for a pilgrim in the state of Ihram to
A. wear sandals
B. cut meat
C. use perfume
D. take a bath.

80. It is compulsory for Zakatul fitr to be paid before
A. Idd-ul adh-ha prayers
B. Idd-ul fitr prayers
C. the month of Ramadhan
D. the month of Muharram.

81. The attribute given to Muhammad **(S.A.W)** by the Quraish of Makka is
A. Al-Faruuq
B. Ar-Swiddiq
C. Al-A'lim
D. Al-Amin.

82. Which one of the following Angels is **correctly** matched with the duty that he performs?
A. Israûl - removing of souls.
B. Izrail - guardian of paradise.
C. Malik - guardian of hell.
D. Mikaeel - blower of the trumpet.

83. Who among the following prophets was the father of prophet Yahya **(A.S)**?
A. Zakariaya **(A.S)**.
B. Yusuf**(A.S)**.
C. Musa **(A.S)**.
D. Suleiman **(A.S)**.

84. An act that enables Muslims earn rewards even after death is
A. performing the five daily prayers
B. assisting those who are in need
C. reciting the Quran every day
D. raising righteous children who pray for them.

25. The reason why Muhammad **(S.A.W)** was taken by Halima Saadiya during his childhood was
A. because his mother had died
B. because she was his relative
C. so that he could gain noble qualities
D. so that he could experience life in the countryside.

86. The first rite performed for a new born baby boy is
A. Aqiqah
B. Adhan
C. naming
D. circumcision.

87. The Prophet who preferred to go to prison rather than commit Zina is
A. Yusuf **(A.S)**
B. Yunus **(A.S)**
C. Issa **(A.S)**
D. Ibrahim **(A.S)**.

88. Which one of the following categories consist of the **correct** recipients of Zakat?
A. Poor, Needy, Orphan.
B. Poor, Needy, Sick.
C. Poor, Debtor, Wayfarer.
D. Poor, Debtor, Widow.

89. Which among the following is an obligatory rite of Hajj
A. drinking the water of Zamzam
B. going round the Kaaba
C. praying in the Prophet's mosque
D. visiting the tomb of the Prophet **(S.A.W)**.

90. An example of Najasatul Mutawasita is the
A. vomit of a human being
B. meat of a pig
C. urine of a dog
D. saliva of a pig.