BRAINWAVE K.C.P.E EXAMINATION PANEL

STANDARD EIGHT

YEAR 2022

003

BRAINWAVE PUBLISHERS

SOCIAL STUDIES & RELIGIOUS EDUCATION

Time :1 Hr 40 min

READ THESE INSTRUCTIONS CAREFULLY.

1. You have been given this question booklet and a separate answer sheet. The question booklet contains 50 questions.
2. Do any necessary rough work in this booklet.
3. When you have chosen your answer, mark it on the **ANSWER SHEET**, not in the question paper.

HOW TO USE THE ANSWER SHEET.

4. Use an ordinary pencil only.
5. Make sure that you have written on the answer sheet.

   YOUR INDEX NUMBER
   YOUR NAME
   NAME OF YOUR SCHOOL

6. By drawing a **dark line** inside the correct numbered boxes mark your full index number (i.e. school code Number and the three -figure candidate's Number) in the grid near the top of the answer sheet.
7. Do not make any marks outside the boxes.
8. Keep your answer sheet as clean as possible and **Do not fold it.**
9. For each questions 1-50 four answers are given. The answers are lettered A, B, C, D. In each case Only One of the four answers is correct. Chose the **correct answer.**
10. On the answer sheet show the correct answer by drawing a dark line inside the box in which the letter you have chosen is written.

Example
In the question Booklet:

34. Which one of the following is a fold mountain found in the Northern hemisphere?
    A. Drakensberg
    B. Ahaggar
    C. Cape Ranges
    D. Atlas

The correct answer is **D (Atlas)**
On the answer sheet:
4. [A] [B] [C] [D] **14.** [A] [B] [C] [D] **24.** [A] [B] [C] [D] **34.** [A] [B] [C] [~~D~~]

In the set boxes numbered 34, the box with letter D printed in it is marked.

11. Your dark line Must be within the box. Make your line as dark as possible.
12. For each question **Only One** box is to be marked in each set of four boxes.

This question papers consists of 10 printed pages.

KANYIBOK AREA.

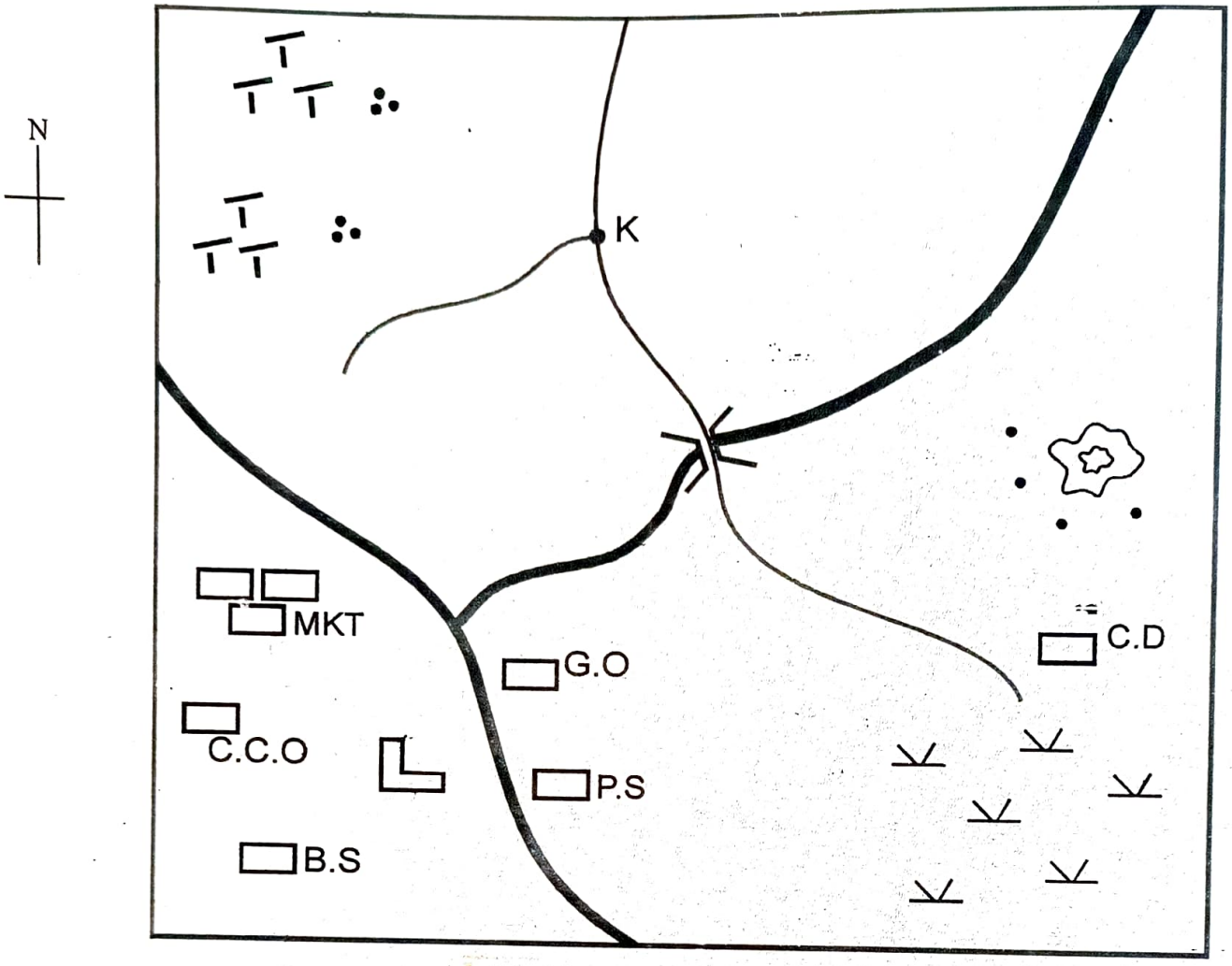

Scale:- 0 1 2 3 4 5 6 7 8 9 10 **Km**

Key:-

	School		Shrubs		River
B.S	Bible school		Tea Plantation		Tarmac road
C.C.O	County commissioner's office		Settlement		Bridge
MKT	Market	**G.O**	Governor's office	**C.D**	Cattle dip
	Quarry	**P.S**	Police station		

Study the map of Kanyibok area above and use it to answer questions 1-7.

1. The highest point in the area is **likely** to be in
   A. North
   B. North West
   C. Centre
   D. South West

2. The administrative head of Kanyibok area is
   A. Governor
   B. County Commissioner
   C. Administrative Police
   D. Chief

3. The settlement pattern in Kanyibok area is **mainly** influenced by the
   A. transport system
   B. drainage system
   C. human activities
   D. social services

4. The feature formed at the point marked **K** is **likely** to be
   A. delta
   B. distributary
   C. meander
   D. confluence.

5. The type of soil found in North West of Kanyibok area is
   A. red earth soil that is slightly acidic
   B. well drained volcanic soil
   C. well drained young soil
   D. well drained red earth soil.

6. People of Kinyabok area are **likely** to be
   A. Traditionalists
   B. Christians
   C. Muslims
   D. Pagans

7. Which one of the economic activities is **not** carried out in Kanyibok area?
   A. Fishing
   B. Mining
   C. Farming
   D. Animal keeping

8. In the traditional African society, clans were made up of people
   A. who have common leader
   B. of the same age set and age group
   C. with a common ancestral origin
   D. from the same village.

9. The revolution of the earth causes
   A. day and night
   B. the occurrence of winter and summer
   C. change of the shape of the moon
   D. the rise and fall of winds and tides.

10. The **main** importance of school administration is to
    A. ensure that the school has enough teachers and staff
    B. retain the beliefs of the school
    C. helps parents discipline their children
    D. prepare the pupils for the adulthood.

11. Which one of the following statements is **true** about the Buganda kings during the pre-colonial period?
    A. They inherited the leadership
    B. They were appointed by members of Lukiko
    C. They were elected by the people
    D. They were appointed by the Mengo.

12. The **main** fish caught in lake Naivasha is **likely** to be
    A. Tilapia
    B. Black bass
    C. Nile perch
    D. Trout.

13. The country that boarder Southern Sudan to the South East is
A. Uganda
B. Ethiopia
C. Ramchel
D. Kenya

14. The amount of water vapour in the atmosphere is measured using
A. barometer
B. dry bulb thermometer
C. thermometer
D. millibars

15. Which one of the following minerals is **correctly** matched with the area it is mined
A. Soda ash - Kerio
B. Fluorspar- Kamwerer
C. Diatomite- Koru
D. Limestone- Magadi

16. Lake Birket was formed as a result of
A. human activity
B. down warping
C. wind action
D. erosion

17. European powers held a conference in Berlin Germany **mainly** to
A. discuss political problem affecting America
B. colonise Africans
C. avoid conflict among European rulers
D. elect leaders for the scramble for Africa.

18. Which one of the following statements describes direct democracy
A. citizens elect representatives to make decision
B. all the decisions are made by the head of state.
C. requires small amount of finance to manage
D all citizens are involved in decision making.

19. Which one of the following statements is true about the administration policy applied in Senegal during colonial period
A. the french were made to learn African language
B. Africans became employees in France
C. Africans were appointed to rule senegal
D. Africans were refused to vote in general election.

20. The best way to curb drugs and substances abuse in school is by
A. arresting the victims
B. giving heavy punishments to drug peddlers
C. creating awareness on dangers of using drugs
D. fencing school compound to keep off drug peddlers.

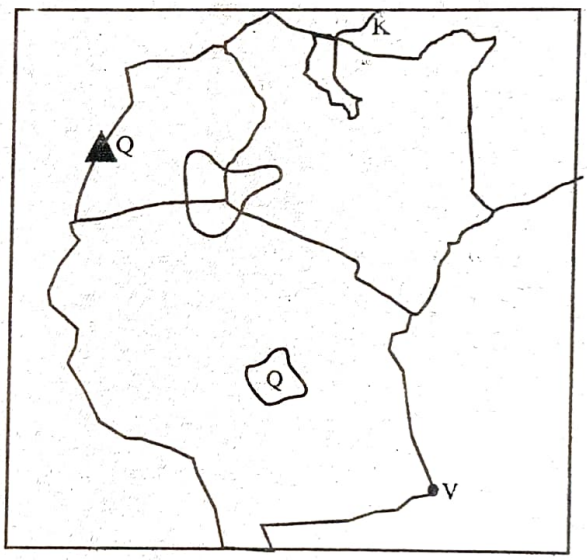

Use the map to answer the following questions.

21. Name the town marked **V**?
A. Tanga
B. Dar es Salaam
C. Mtwara
D. Dodoma

22. What is the main reason why the area marked **Q** is sparsely populated?
A. Unfavorable climate
B. Pests and diseases
C. Overflooding
D. Overgrazing and overstocking

23. The river marked **K** is likely to be
A. R. Tana
B R.Kerio
C. R. Nile
D. R. Omo

24. The land mass marked **Q** is **likely** to be
A. Kilimanjaro
B. Elgon
C. Ruwenzori
D. Nyirangogo

25. Which one of the following is a negative result of mining in major mining zones in Africa?
A. Earning foreign exchange.
B. Improvement of roads and communication
C. Earning income and revenue.
D. Displacement of people.

26. Three of the following are indigenous. Which one is **not**?
A. Teak
B. Ebony
C. Spruce
D. Rose wood.

27. Which of the following archeological sites in Eastern Africa is **correctly** matched with the country where it is located?

A. Peninj	Tanzania
B. Magozi	Ethiopia
C. Naorotome	Uganda
D. Hadar-	Sudan

28. In Kenya members of parliament are sworn by the
A. the clerk of the national assembly
B. the speaker
C. the chief whip
D. the sergeant at arms

29. Which one of the following communities practices participatory democracy before the arrival of the European?
A. Baganda
B. Khoikhoi
C. Soninke
D. Nyamwezi

30. Three of the following Traditional African leaders welcomed the Europeans in their territories **except**
A. Kabaka Mwanga
B. Kabaka Mutesa
C. Lenana
D. Lewanika

31. Which African country was assisted by organisation of African unity during her struggle for independence?
A. Tanzania
B. Burkina Farso
C. Mozambique
D. Angola

32. The following are statement about an Africa prominent leader
(i) Became a president of his country
(ii) He was an army officer
(iii) Constructed major development projects
The leader described is **likely** to be
A. Kwame Nkrumah
B. Daniel Moi
C. Nelson Mandela
D. Gamal Abdel Nasser.

33. The National Game Reserves in Kenya are managed by
A. Kenya wild life Service
B. National Govenrment
C. Local Govenrment
D. Game Wardens

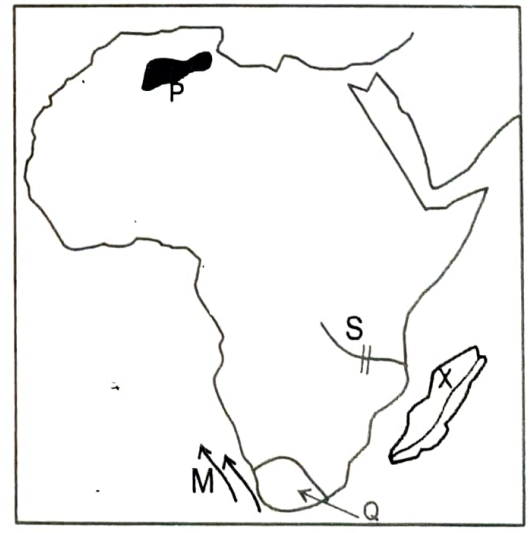

Use the map to answer the questions 34-38.

34. The mass marked **P** was formed through
A. faulting and rising at beneath rocks
B. twising of rocks on the earth surface
C. erupting of molten rock
D. sinking of the landmass

35. The vegetation zone marked *X* is **likely** to be
A. Equatorial rain forest
B. Tropical vegetation
C. Temperature grassland
D. Mediterranean vegetation

36. The horizontal water movement marked **M** is **likely** to be
A. Walvis bay cold current
B. Agulhas cold current
C. Canary warm current
D. Benguela warm current.

37. The **main** trees in higher altitude in the vegetation marked **Q** are mainly;
A. esparto
B. cirrus trees
C. coniferous trees
D. indegenous tree

38. The river project marked **S** was **mainly** constructed to
A. solve the landlessness
B. production of electric power
C. increase food production
D. control floods

39. A place where skins and hides are made into leather in an example of _____ industry.
A. manufacturing
B. assembly
C. processing
D. service

40. The **main** contribution of cottage industry in Kenya is that
A. earns the government foreign exchange
B. promotes self-reliance
C. earns revenue to the government
D. causes pollution in the environment.

41. African forest regions should be conserved **mainly** because
A. they provide medicinal drugs
B. boosts paper production
C. provide habitats for animals
D. they provide water catchment zones.

42. The **main** contribution of petroleum to the economy on Nigeria is that it has led to
A. the development of transport network
B. an increase in energy supply
C. an increase in foreign exchange
D the creation of job opportunities

43. Below are some ways used for predicting the coming of rainy season.
(i) Observing clouds
(ii) Observing balloons
(iii) Measuring humidity of the air
(iv) Observing the shape of the moon
Which combination of the ways listed above consists of traditional methods of predicting weather
A. (i) and (iv)
B. (i) and (iii)
C. (ii) and (iii)
D. (iii) and (iv)

44. Which one of the following countries is **correctly** matched with its capital city
A. Mali- Ndjamena
B. South Africa- Bloemfontein
C. Chad- Accra
D. Ghana- Lagos.

45. Game parks have been established in Kenya mainly to
A. increase meat supply
B. make good use of dry lands
C. ensure safety of wildlife
D. control movements of mammals.

46. Three of the following statements are true about the Tswana pastoralists. Which one is **not**?
A. They live in the wetter parts of their country
B. They keep large herds of livestock
C. They use some of their animal to pay bride
D. They grow food crops around their temporary shelters.

47. Which one of the following is **not** a function of the body in charge of election in Kenya?
A. Creating new constituencies
B. Campaigning for candidates
C. Registering voters
D. Announcing election results.

48. Which one of the following cash crops are **mainly** grown in Zanzibar?
A. Cocoa
B. Sugarcane
C. Pyrethrum
D. Cloves

49. Fresh flowers from the farm are transported to the airport by
A. air
B. railway
C. road
D. cable

50. Which one of the following is the reason why madaraka day is celebrated in Kenya?
A. To remember the day when self governance was attained
B. To remember the day freedom fighters were arrested
C. To remember the day when Mau Mau movement started
D. To remember the day Kenya became a colony.

51. Which one of the following tourists attraction in Africa **is correctly** matched with the country where it is found?
A. Kruger Dark- Egypt
B. Ancient town of Marakech- Morocco
C. Victoria falls -Kenya
D. Sandy beaches- Ethiopia.

52. In Kenya civil marriage is conducted by
A. religious leader
B. mayor
C. magistrate
D. clan elder

53. Which one of the following titles used in Buganda kingdom during pre-colonial period was used to refer to the chief justice?
A. Mengo
B. Kabaria
C. Omulamuzi
D. Omwanika

54. The **main** reasons why East African community (EAC) was established in 1967 was to
A. promote trade among members states
B. fight against famine and drought
C. facilitate free movement of people within members states
D. promotes co-operation among member states

55. The main language in central Africa is likely to be
A. Kwa speakers
B. Semitic speakers
C. Bantus speakers
D. Khoisan

56. River Nile and river Niger have one thing in common, It is that both rivers
A. originate from same lowlands
B. end in the Atlantic ocean
C. are navigable throughout the course
D. have delta at the mouth.

57. Which one of the following groups of countries in Africa was colonised by the French
A. Mali, Namibia, Uganda.
B. Senegal, Mali, Somalia.
C. Togo, Angola, Cameroon.
D. Somalia, Cameroon, Libya.

58. In Kenya, a person becomes the speaker of the national assembly through
A. election by the president
B. election by member of parliament
C. nomination by the electoral body
D. election by the registra of parliament.

59. Three of the following statements are true about Kenya's national anthem which one is not?
A. It promotes patriotism
B. It is a form of entertainment
C. It is a prayer
D. Unites the citizens

60. The **main** work of the police force in kenya is to
A. make laws
B. punish law breakers
C. maintaining order
D. protect the borders

SECTION B.
CHRISTIAN RELIGIOUS EDUCATION.

61. Human beings were chased out of the garden of Eden according to the story of the fall of man in Genesis 3:1-24 because
A. they run away from God
B. they disobeyed God's command
C. Adam and Eve were afraid
D. they were ashamed on their doing.

62. Abraham left Haran to an unknown land because he
A. wanted to obey his parents
B. wanted to obey God
C. had many animals
D. wanted to get more land.

63. Which one of the following activities was performed by the Israelites during the Passover night in Egypt? They
A. smeared blood on the door post
B. selected animals for sacrifice
C. prayed in the synagogue
D. collected manna and drank water

64. Which one of the following commandments promises long life for those who obey it?
A. "Observe the Sabbath day and keep it holy"
B. "Respect your parents"
C. "Worship no other god but me"
D. "Do not commit adultery'

65. Who among the following people was a judge in Israel
A. Elkanah
B. Esther
C. Abraham
D. Deborah

66. "I chose you before I gave you life, and before you were born I selected you to be a prophet" These words were spoken by God to prophet
A. Micah
B. Samuel
C. Jeremiah
D. Amos

67. Who among the following women witnessed the dedication of baby Jesus in the temple?
A. Elizabeth
B. Anna
C. Mary Magdalene
D. Martha

68. "You are my own dear son. I am pleased with you." These words were spoken during the
A. resurrection of Jesus
B. transfiguration of Jesus
C. birth of Jesus
D. baptism of Jesus.

69. Which one of the following statements is a teaching of Jesus from the sermon on the mountain?
A. Love God with all your heart.
B. Let the children come to me.
C. Happy are the pure in heart.
D. You must be born again.

70. Jesus teaches about forgiveness in the parable of
A. a friend at midnight
B. the prodigal son
C. the mustard seed
D. the sower

71. The **main** reason why Jacob worked for Laban was because he wanted to
A. please his parents
B. keep himself busy
C. continue living with him
D. get a wife.

72. King Solomon is **mainly** remembered in Israel because he
A. married many wives
B. built the temple
C. built a huge palace
D. ruled with wisdom

73. Which one of the following miracles was performed by **both** Elisha and Jesus?
A. Healing the lame
B. Healing lepers
C. Multiplying the oil
D. Turning water into wine

74. The prophet who referred to the messiah as the "Prince of peace" was
A. Nathan
B. Samuel
C. Amos
D. Isaiah

75. Which one of the following activities was being performed by Zachariah when angel Gabriel visited him?
A. Burning incense.
B. Reading the scripture.
C. Cleaning the temple.
D. Giving offerings.

76. The similarity between annunciation of the birth of John the baptist and Jesus is that both
A. occurred in the temple
B. the babies were to be born at the same time
C. names of babies were given
D. the parents believed the message.

77. Jesus showed his love for children by
A. placing his hands on them
B. giving them gifts
C. listening to their songs
D. playing with them.

78. Who among the following people was raised from death by Jesus
A. Nicodemus
B. Martha
C. Jairus daughter
D. The window of Nain.

79. Which one of the following words were spoken by the Roman officer who witnesed the death of Jesus on the cross?
A. "Today salvation has come"
B. "Save yourself and us"
C. "Father pardon him"
D. "Surely this was a righteous man"

80. The disciples who ran to the tomb to find out whether Jesus had resurrected is
A. Philip
B. Peter
C. James
D. Andrew.

81. Which one of the following acts of worship was done by Paul and Silas when they were in prison? They
A. took the Holy communion
B. sang hymns
C. repented their sins
D. read scriptures

82. Gifts are given to couple during the wedding in both traditional African communities and Christianity mainly to
A. make them feel important
B. show that the two are special
C. ensure they have property in their home
D. make them responsible.

83. Who among the following people were not specialist in traditional African community
A. Rainmakers
B. Warriors
C. Prophets
D. Diviners.

84. The best way a Christian can show respect for authority is by
A. obeying the law of the country
B. praying for the leaders
C. voting for the leaders
D. taking part in development projects

85. Chirchir your deskmate tells you that he has a fifty shilling note which he picked from the class teacher's hand bag. As a Christian what advice would you give him? Tell him to
A. buy for you some biscuits
B. buy a book for himself
C. give it to the classmates
D. return it to the teacher.

86. After assisting her mother with house works, Perez realises that he has some extra time. As a Christian the best way to spend it is by
A. visiting her friend Amos
B. visiting the aged
C. watching films
D. playing football.

87. Lamard a standard eight pupil is lazy and does not complete his class work. How best would you help him overcome this problem?
A. Tell her to ask her brother to do it for him
B. Do the work for him
C. Encourage him to do it
D. Give him your work to copy.

88. Which one of the following actions does not lead to the spread of HIV and AIDS?
A. Donating blood
B. Sharing injection needles
C. Sexual immorality
D. Shaking hands.

89. Which one of the following is the main reason why Christian condemn misuse of drugs? It
A. leads to insecurity
B. leads to poverty
C. defiles the body
D. causes insecurity.

90. Who among the following people were sent to take money to help the believers in Judea?
A. Philip and Mathew
B. Andrew and Mathias
C. Barnabas and Saul
D. Silas and James.