Teacher.co.ke

232/1

PHYSICS

MARKING SCHEME

SECTION A (25 MARKS) ***(Answer ALL the questions in the spaces provided)***

1.

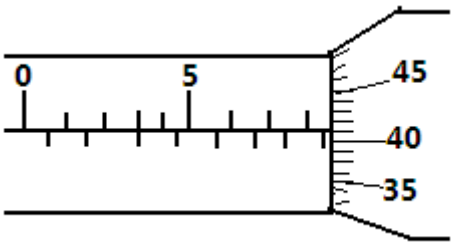

What is the reading on the micrometer screw gauge shown below with an error of +0.5mm?

   (1mk)

M.S.R = 8.5 mm ✓ *Actual reading = 8.96 – 0.5 = 8.46mm* ✓

S.S.R = (0.01 × 46) = 0.46mm ✓

= 8.96mm ✓

2. In a ball and ring experiment, the ball goes through the rings at room temperature. When it is heated it does not go through the ring, but when left on the ring for some time, it goes through. Explain this observation (2mks)

   The ball expands when heated and cannot go through the ring ✓*, but when left on the ring for sometime it heats the ring causing the ring to expand hence it passes through* ✓

3. In the study of free fall, it is assumed that the force F acting on a given body of mass, m, is gravitational, given by F = ma. State **two** other forces that act on the same body (1mk)

   Up thrust and frictional force ✓

4.

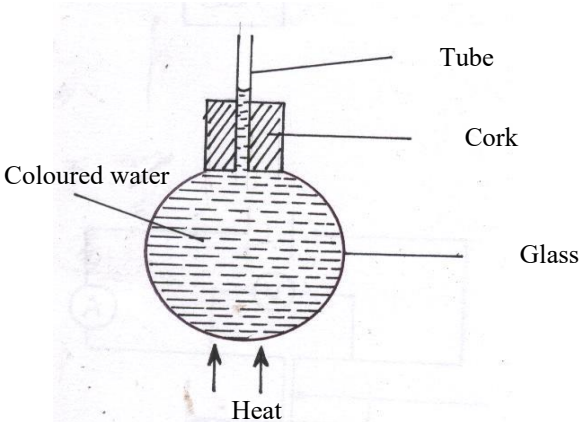

In the set up shown below, it is observed that the level of the water initially drops before starting to rise. Explain this observation (2mks)

Download this and other FREE materials from https://teacher.co.ke/notes

For more FREE KCSE Mocks, Notes, Exams, and Past Papers Visit https://Teacher.co.ke/notes/

Teacher.co.ke

Glass flask expands first, creating more volume for water ✓. Water then expands increasing its level in the tube ✓

5. Distinguish between **speed** and **velocity.** (2mks)

Speed is the distance covered per u nit time, ✓ while velocity of the sped is in a specified direction ✓.

6. State how the pressure in a moving fluid varies with speed of the fluid. (1mk)

Pressure is inversely proportional to the speed/speed increases as pressure decreases

7. A piece of metal weighs 3N in air and 2N when totally immersed in water. Calculate the volume of the metal (3mks)

Up thrust = weight of water displaced by the metal

Wt of water displaced = wt in air –wt in water – (3 – 2) = 1N ✓

Mass of water displaced = $\frac{1}{10} = 0.1kg$ ✓

Density of water = 1000kgm^{-3}

Vol. of the water displaced = $\frac{0.1}{1000} = 0.001m^3$ ✓

Therefore vol. of metal = 0.001m^3

8. Explain how a person is able to drink a soda using a drinking straw. (2mks)

He sucks the air in the straw reducing the pressure inside the straw ✓1. The greater atmospheric pressure outside pushes the liquid into the mouth ✓1

9. Give a reason why air is not commonly used as the fluid in a hydraulic lift. (1mk)

Air is incompressible ✓

Download this and other FREE materials from https://teacher.co.ke/notes
For more FREE KCSE Mocks, Notes, Exams, and Past Papers Visit https://Teacher.co.ke/notes/

Teacher.co.ke

10. State **one** assumption made when estimating the size of an oil molecule in the oil drop experiment. (1mk)

The oil drop is a perfect sphere ✓
The oil patch is circular ✓

11.

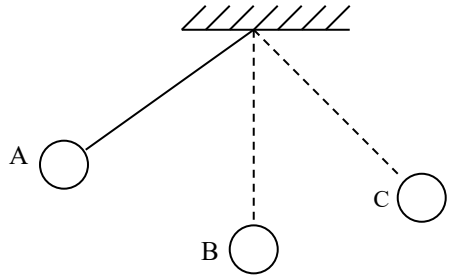

The figure below shows a swinging pendulum.

State the energy conservation taking place as the pendulum moves from A to B and B to C (2mks)

From A to B, potential energy changes to kinetic energy ✓
B to C, kinetic energy changes to potential energy ✓

12.

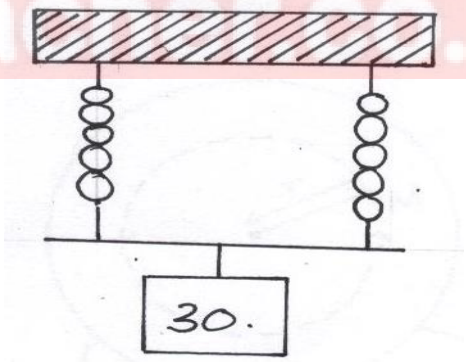

The identical springs of spring constant 3N/cm are used to support a load of 30N as shown.

Determine the extension on each spring (3mks)

Each spring experiences a force of $\frac{30}{2} = 15N$ ✓

$F = ke$ ✓ $e = \frac{F}{k} = \frac{15}{3} = 5cm$

Each spring extends to 5cm ✓

13. In a vacuum flask, the walls enclosing the vacuum are silvered on the inside. State the reason for this. (1mk)

Download this and other FREE materials from https://teacher.co.ke/notes
For more FREE KCSE Mocks, Notes, Exams, and Past Papers Visit https://Teacher.co.ke/notes/

Teacher.co.ke

To reflect the outwards or inwards✓ hence reduce heat loss by radiation✓

14. State the features that govern the strength of a spiral spring of a given material. (2mks)

Thickness of the wire✓ Diameter of the coil✓

15.

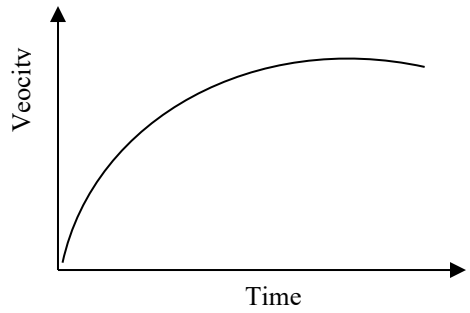

Sketch velocity-time graph of a body moving down a viscous fluid. (1mk)

✓

SECTION B (55 MARKS)

(Answer ALL the questions in the spaces provided)

16. (a) State the principle of conservation of linear momentum. (1mk)

For a system of colliding bodies, the total linear momentum remains constant ✓provided no external forces act✓

(b) Calculate the recoil velocity of a gun of mass 0.4kg which fires a bullet of mass 0.0045kg at a velocity of $400ms^{-1}$ (3mks)

Momentum of the bullet = m × v ✓

$= 0.004 \times 400$

$= 1.8\ kgms^{-1}$

Momentum before firing = momentum after firing ✓

$0 = 1.8 + 0.4v$

$v = \frac{-1.8}{0.4}$

$v = 4.5\ ms^{-1}$ ✓

(i) State **two** factors which affect frictional force of a body (2mks)

Normal reaction✓
Nature of the surface in contact✓

Download this and other FREE materials from https://teacher.co.ke/notes
For more FREE KCSE Mocks, Notes, Exams, and Past Papers Visit https://Teacher.co.ke/notes/

Teacher.co.ke

(ii) Suggest **three** ways in which friction can be minimized (3mks)

By use of ball bearings ✓
Lubrication by use of oils ✓
Rollers ✓

(iii) State **three** advantages of friction (3mks)

Enables one to walk ✓
Enables the car to stop when breaks are applied ✓
Lighting fire-matchstick lights because of its friction with the rough surface ✓

17.

a)

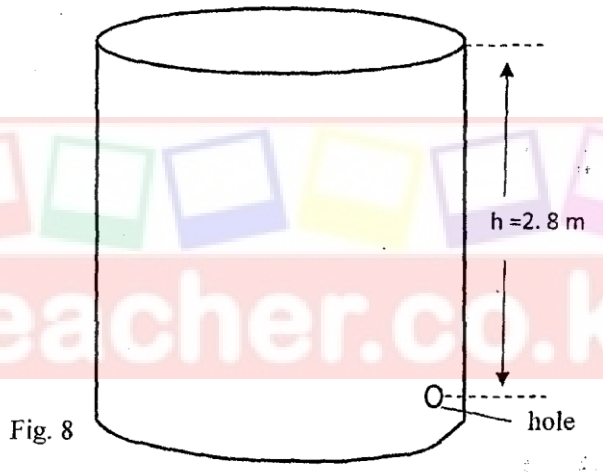

Fig. 8

Fig. 8 shows a cylindrical can filled with a liquid of density 0.8 gcm^{-3}. A hole of diameter 2.0 cm is drilled at a depth of 2.8 m from the top of the can.

Determine:

i. The cross-sectional area of the hole. (2mks)

$A = \pi r^2$

$= 3.142 \times \left(\frac{2}{200}\right)^2$ ✓1

$= 3.142 \times 10^{-4}\ m^2$ ✓1

ii. The maximum pressure exerted by the liquid at the hole. (2mks)

$p = h\rho g$ ✓1
$= 2.8 \times 0.8 \times 1000 \times 10$
$= 2.24 \times 10^4\ Pa$ ✓1

For more FREE KCSE Mocks, Notes, Exams, and Past Papers Visit https://Teacher.co.ke/notes/
Download this and other FREE materials from https://teacher.co.ke/notes

Teacher.co.ke

iii. The maximum force exerted on a jet of liquid through the hole. (2mks)

$F = P \times A$ ✓1
$= 2.24 \times 10^4 \times 3.142 \times 10^{-4}$
$= 7.0381N$ ✓1

b) State the principle of moments (1mk)

When a body is in equilibrium, the sum of clockwise moments about a point is equal to the sum of anticlockwise moments about the same point ✓

c)

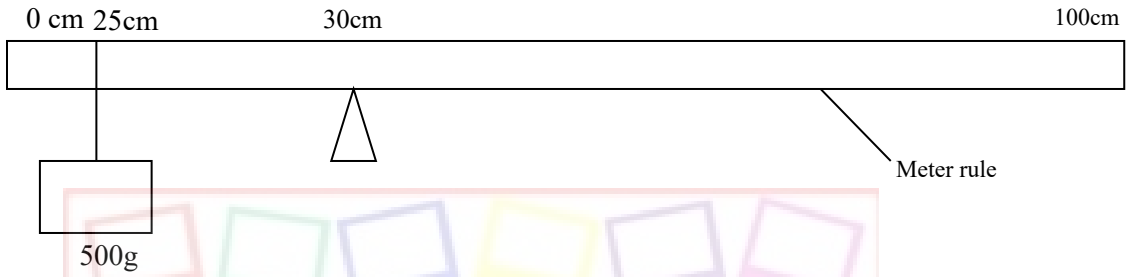

A metre rule whose centre of gravity is at the 50cm mark balances at the 35cm mark when a mass of 500g is placed at the 25cm mark as shown in the figure 8 below

i. Determine the mass of the meter rule (3 mks)

Sum of anticlockwise moments = sum of clockwise moments ✓

$$5 \times 0.05 = M \times 10 \times 0.2 \checkmark$$

$$M = \frac{0.25}{2} = 0.125kg \checkmark$$

ii. With the metre rule remaining on the knife-edge at the 30 cm mark, a mass of 125g is suspended from the 70 cm mark. The mass of 500g is moved until the rule is balanced. Determine the new position of the 500g mass (3 mks)

$$1.25 \times 0.2 + 1.25 \times 0.4 = 5 \times x \checkmark$$

$$X = {}^{0.75}\!/_{5} \checkmark$$

0.15m ✓ *or new position is at the 10 cm mark* ✓

18.

a) For a body moving with a constant acceleration, a , show that:

i. V = u + at where v and u are the final and initial velocities respectively while t is the time taken (2mks)

Acceleration is there when there is increase in velocity from u to v

For more FREE KCSE Mocks, Notes, Exams, and Past Papers Visit https://Teacher.co.ke/notes/
Download this and other FREE materials from https://teacher.co.ke/notes

Teacher.co.ke

$a = \frac{v-u}{t}$ ✓

$at = v - u$

$V = u + at$ ✓

ii. S = ut + ½at² where S is the distance covered (2mks)

Displacement = average velocity x time

$S = \frac{u+v}{2} \times t$

but $v = u + at$

$S = \left(\frac{u+u+at}{2}\right) \times t$ ✓

$= \left(\frac{2u+at}{2}\right) \times t$

$S = ut + ½ at^2$ ✓

iii. A car of mass 1200kg moving at 90km/h is brought to rest over a distance of 20m. Calculate the breaking force (3mks)

$S = 20m \quad u = 25m/s \quad V = 0$

$V^2 = M^2 + 2as \quad = V = 90 \times {}^5/_{18}$

$= 25m/s$ ✓

$O = 25^2 + 2 \times 20 \times a$

$625 = -40a$

$a = -15.625m/s^2$ ✓

$F = M \times a = 1200 \times 15.625$

$= 18,750N$ ✓

b) An object is projected vertically upwards with a velocity of 200m/s. Calculate:

i. Its velocity after 5 seconds (2mks)

$u = 200m/s,\ a = -g = -10ms^{-2}$ ✓

$V = u - gt$

$= 200 - 10 \times 5 = 200 - 50 = 150m/s$ ✓

ii. The distance covered in the first 8 seconds (2mks)

$S = ut - ½ g t^2$ ✓

$t = 2w \times 8 - ½ \times 10 \times 8^2$

$= 1600 - 320$

$= 1280m$ ✓

iii. The maximum height reached (2mks)

$V = 0, \quad U = 200m/s$

For more FREE KCSE Mocks, Notes, Exams, and Past Papers Visit https://Teacher.co.ke/notes/

Download this and other FREE materials from https://teacher.co.ke/notes

Teacher.co.ke

$V^2 = U^2 - 2gH$ ✓

$O = 200^2 - 2 \times \underline{10} \times H$

$200^2 = 20H$

$H = \frac{200 \times \cancel{200}10}{\cancel{20}} = 2000M$ ✓

c)

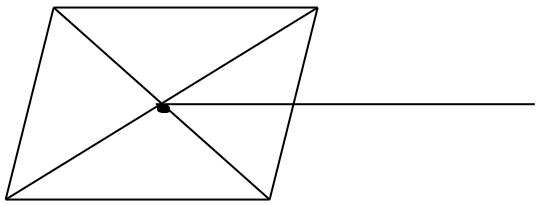

The figure below shows a uniform cardboard in the shape of a parallelogram.

C.O.G ✓

Locate the centre of gravity of the cardboard. (1mk)

d) Two samples of bromine vapour are allowed to diffuse separately under different conditions, one in a vacuum and the other in air. State with reasons the conditions in which bromine diffuse slower. (2mks)

Slower in air ✓*, as the air particles collide with bromine particles hence low rate of diffusion.* ✓

19.

a) State **two** factors affecting stability of body (2mks)

Area of the Base ✓*Position of Centre of Gravity* ✓

b)

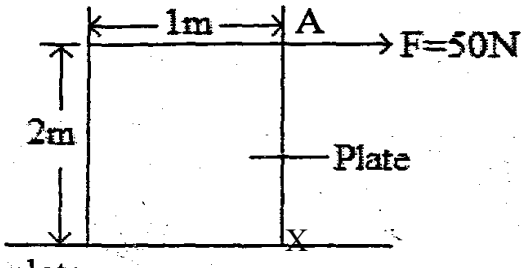

The figure below shows a metal plate 2 m long, 1M wide and negligible thickness. A horizontal force of 50 N applied at point 'A' Just makes the plate tilt.

Calculate the weight of the plate. (3mks)

Taking moments about X;

Clockwise moments = Anticlockwise moments ✓

$2 \times 50 = 0.5 \times W$ ✓

$100 = 0.5W;\ W = \frac{100}{0.5} = 200N$ ✓

For more FREE KCSE Mocks, Notes, Exams, and Past Papers Visit https://Teacher.co.ke/notes/

Download this and other FREE materials from https://teacher.co.ke/notes

Teacher.co.ke

c)

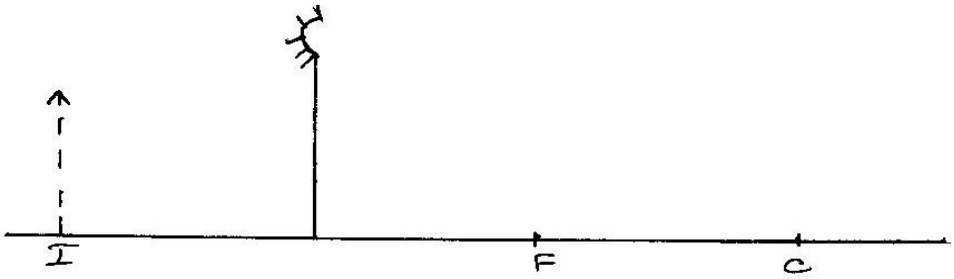

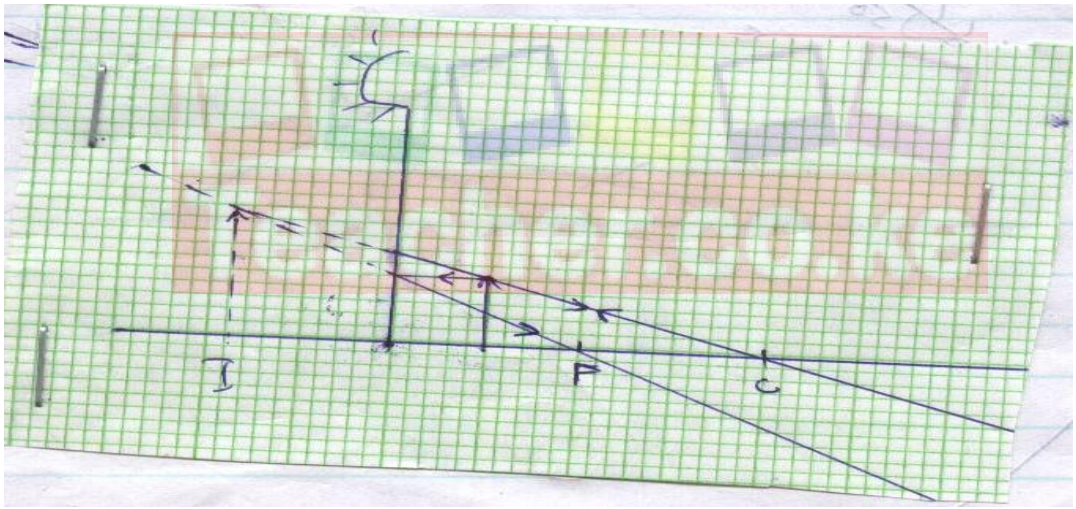

Fig 4 shows an image I formed by an object placed in front of a convex mirror. C is the Centre of curvature of the mirror. Using ray diagram, locate the object position. (3mks)

d)

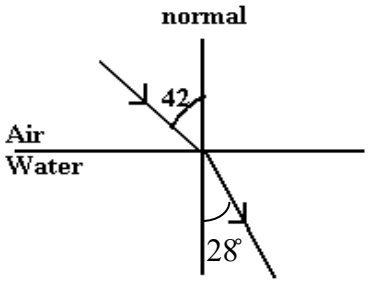

Fig 6 (i) and (ii) show refraction of light at air-water interface. Determine angle Ø in figure 6(ii) (3mks)

(i) Fig 6.

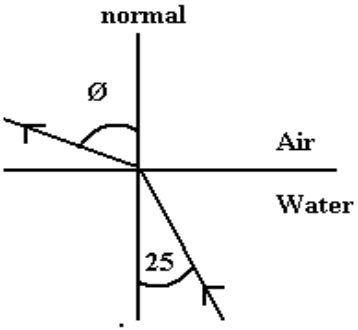

(ii)

For more FREE KCSE Mocks, Notes, Exams, and Past Papers Visit https://Teacher.co.ke/notes/

Download this and other FREE materials from https://teacher.co.ke/notes

Teacher.co.ke

$n = \frac{Sin\ 42°}{Sin\ 28°} = 1.425$ ✓

Refractive index of water = 1.425

$\therefore \frac{1}{n} = \frac{Sin\ 25°}{Sin\ \emptyset}$ ✓

$$Sin\ \emptyset = Sin\ 25° \times 1.425 = 0.6024$$

$\emptyset = Sin^{-1}0.6024 = 37.04°$ ✓

e)

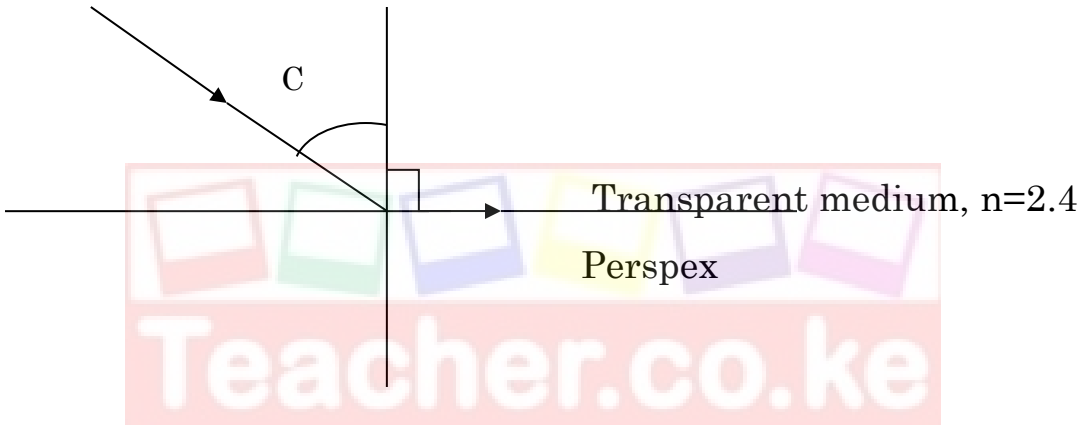

A ray of light now travels through a transparent medium into the Perspex as shown in the figure below:

Calculate the critical angle (3mks)

$n = \frac{1}{Sin\ c}$; ✓

$2.4 = \frac{1}{Sin\ c}$

$\therefore Sin\ c = \frac{1}{2.4}$ ✓; C= $Sin^{-1}0.4167 = 24.6°$ ✓

For more FREE KCSE Mocks, Notes, Exams, and Past Papers Visit https://Teacher.co.ke/notes/

Download this and other FREE materials from https://teacher.co.ke/notes